KIDDY MSK

Nume:

SCĂDERI

Rezolvă scăderile tăind elementele corespunzătoare, apoi scrie rezultatul pe linie.

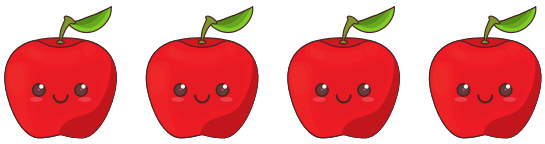

4 – 2 = _____

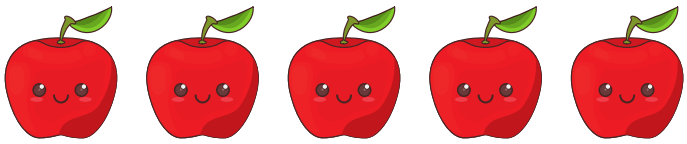

5 – 2 = _____

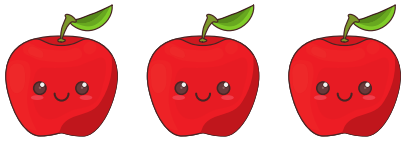

3 – 2 = _____

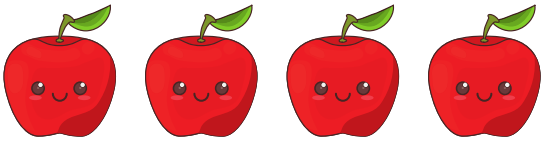

4 – 1 = _____

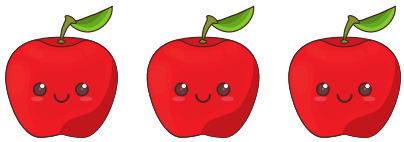

3 – 1 = _____

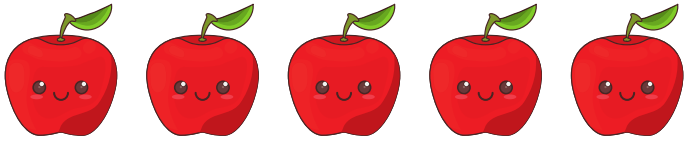

5 – 1 = _____

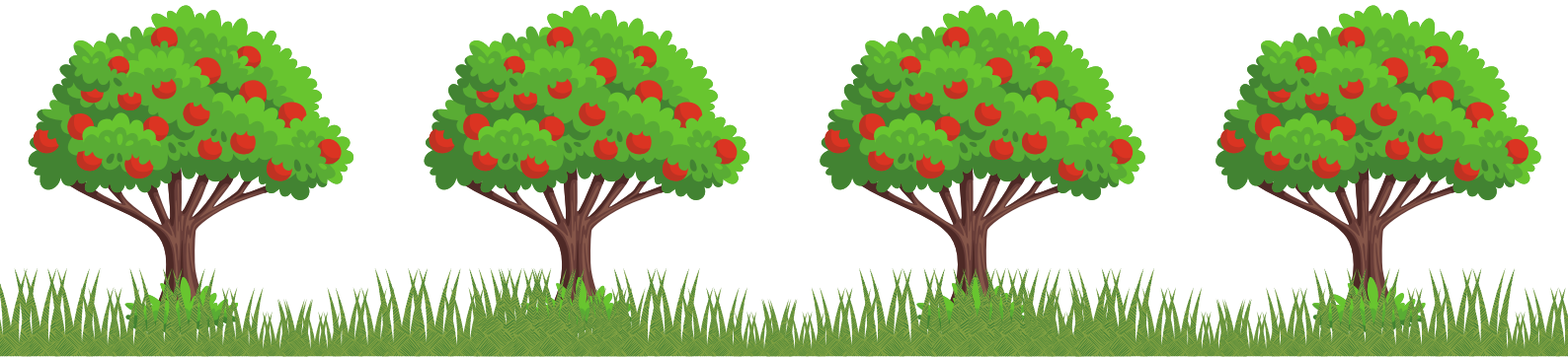

KIDDY MSK

Nume:

SCĂDERI

Rezolvă scăderile tăind elementele corespunzătoare, apoi scrie rezultatul pe linie.

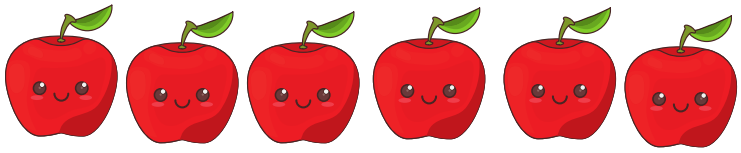

6- 2 = _____

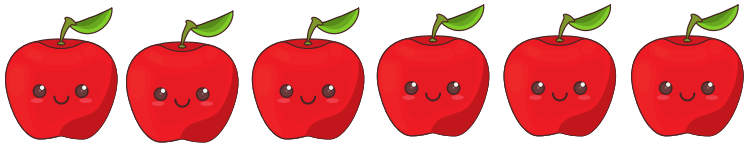

6- 0 = _____

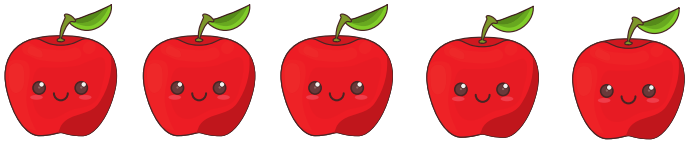

5- 2 = _____

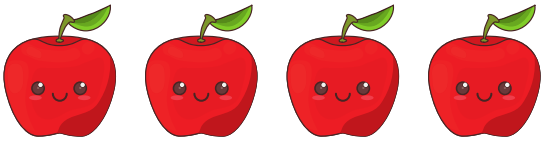

4 - 1 = _____

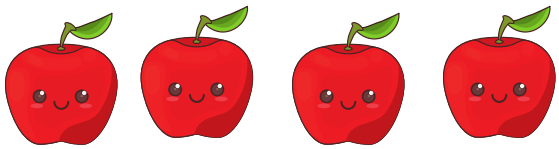

4-3 = _____

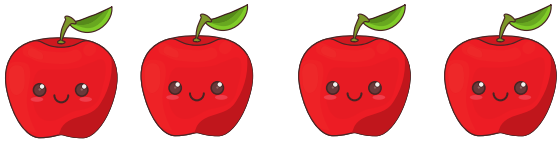

4-4 = _____

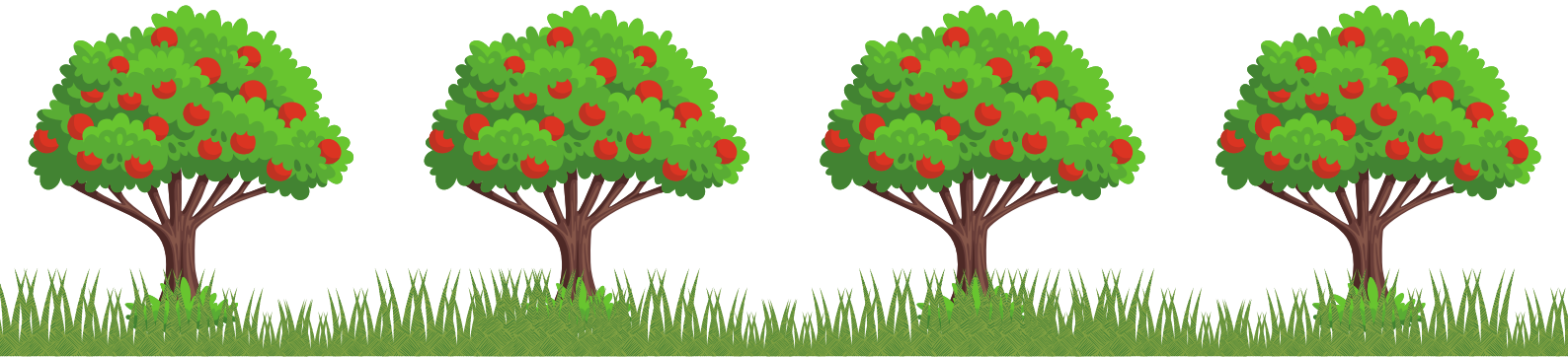

Nume:

SCĂDERI

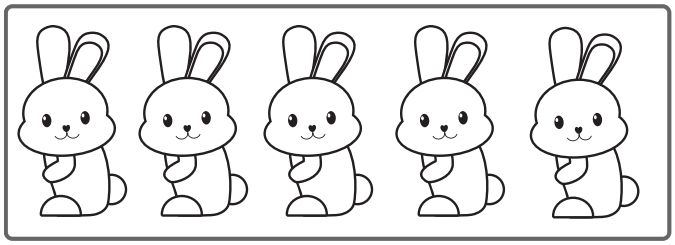

5 - 2 =

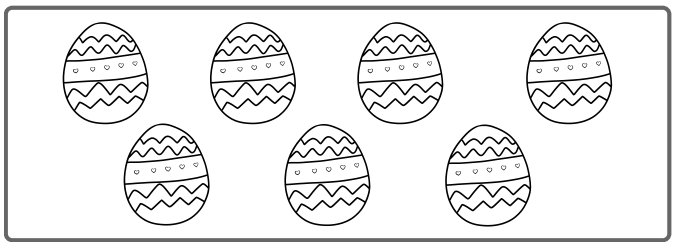

7 - 4 =

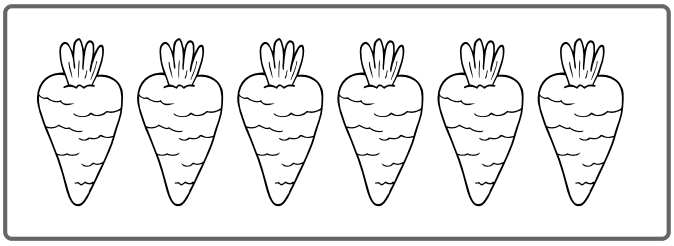

6 - 1 =

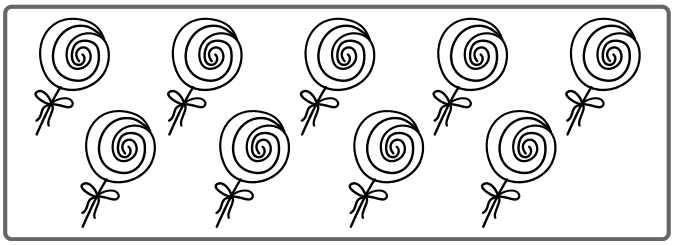

9 - 3=

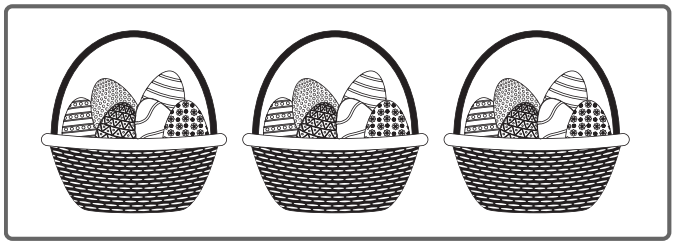

3 - 3=

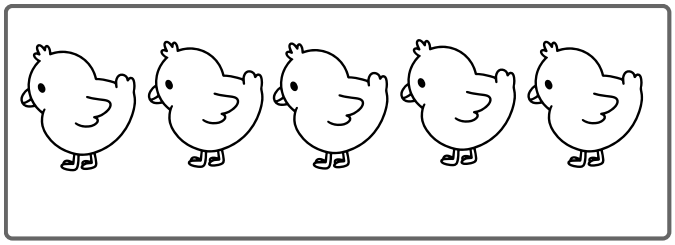

5 - 2=

Nume:

SCĂDERI

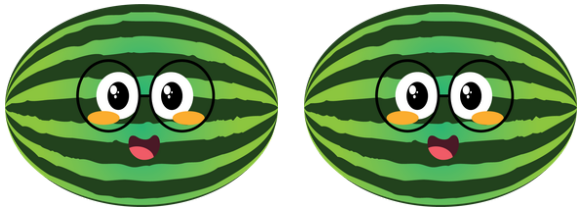	2-1 =
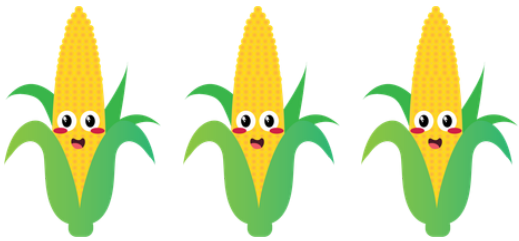	3-1 =
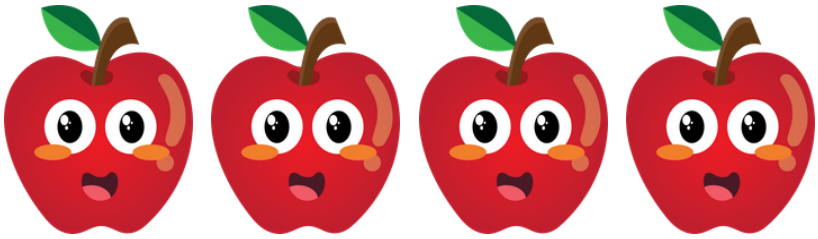	4-3 =
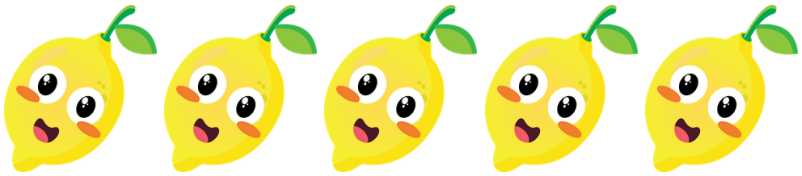	5-1 =
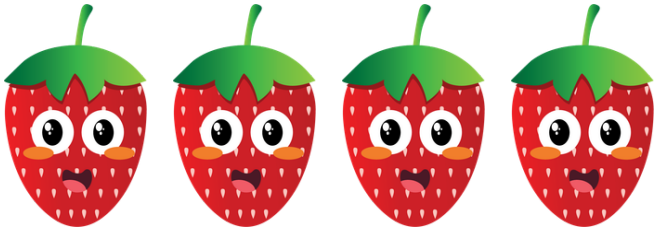	4-2 =

KIDDY MSK

Nume:

SCĂDERI

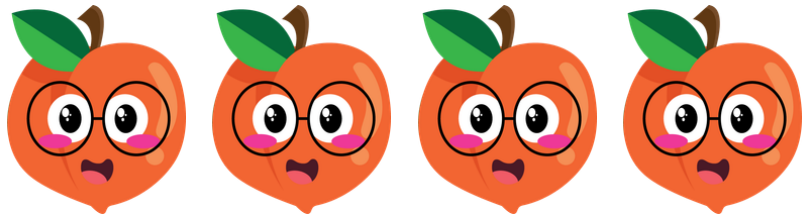	4-1 =
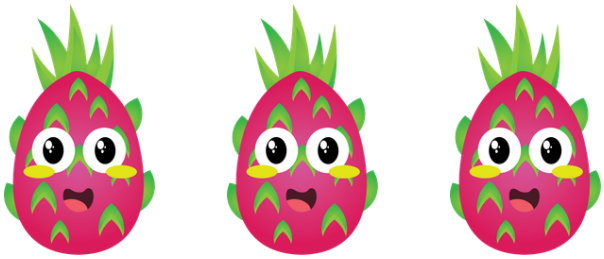	3-3 =
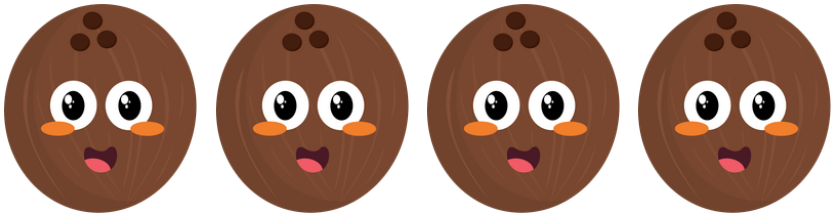	4-2 =
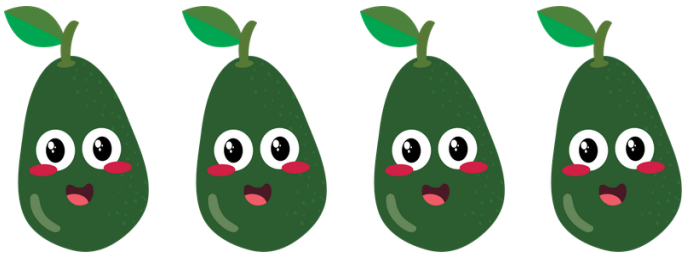	4-3 =
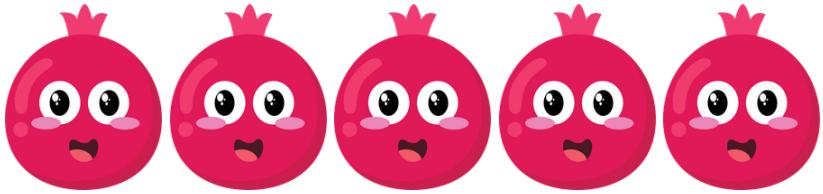	5-3 =

KIDDY MSK

Nume:

SCĂDERI

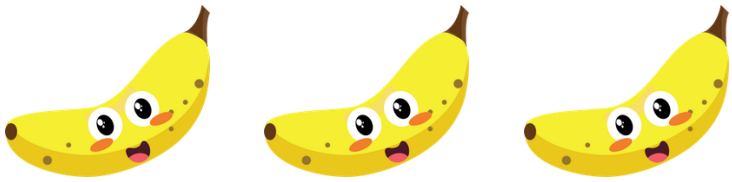	3-2 =
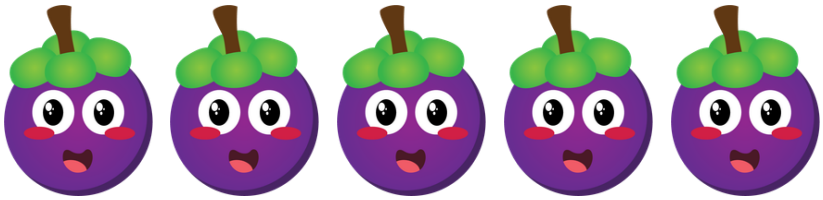	5-2 =
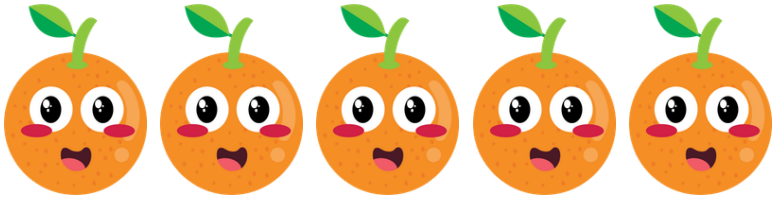	5-3 =
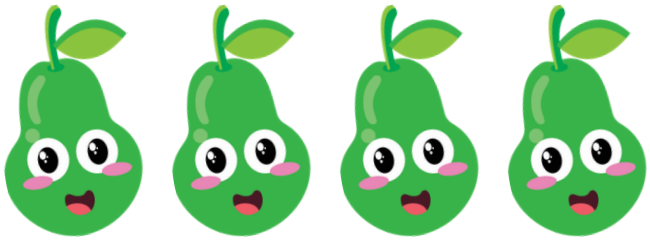	4-4 =
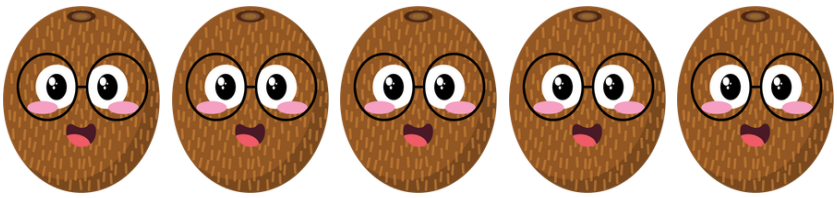	5-5 =

Nume:

SCĂDERI

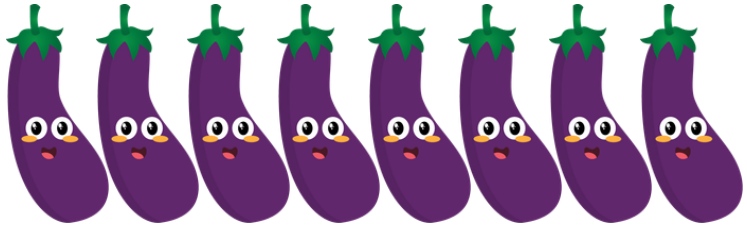	8-4 =
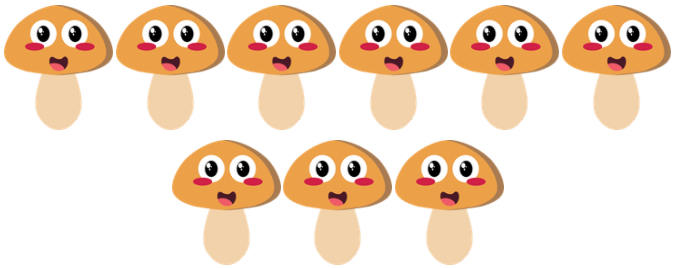	9-5 =
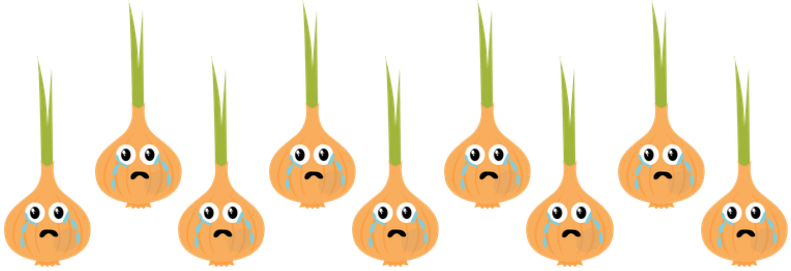	9-6 =
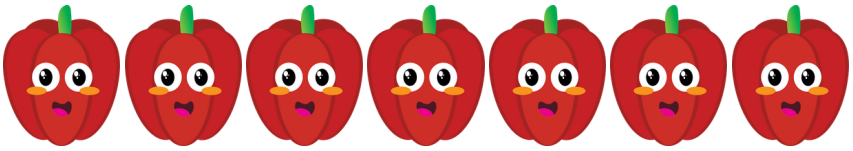	7-5 =
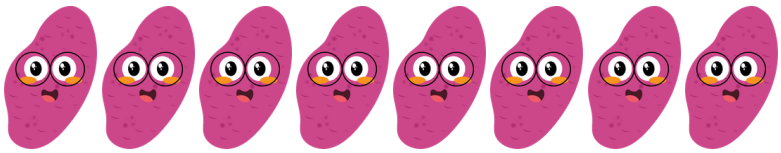	8-6 =

KIDDY MSK

Nume:

SCĂDERI

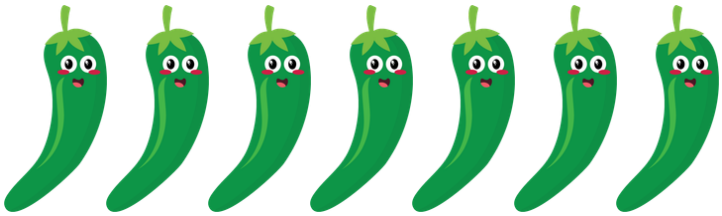	7-2 =
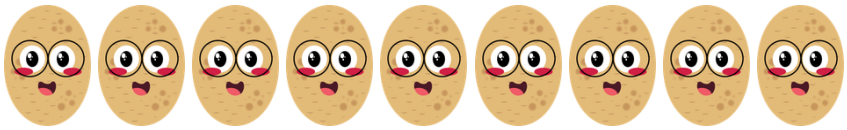	9-4 =
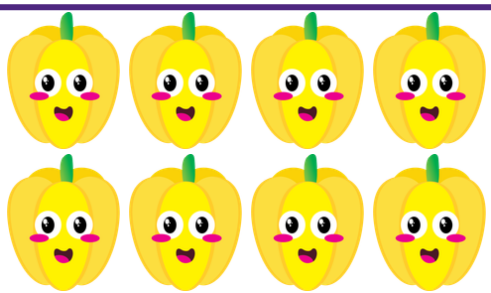	8-3 =
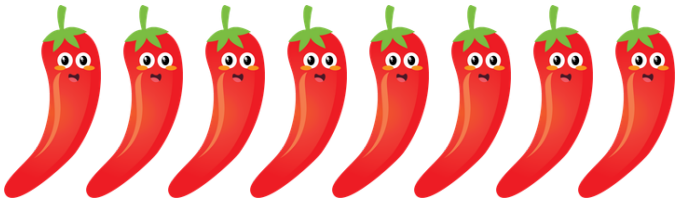	8-5 =
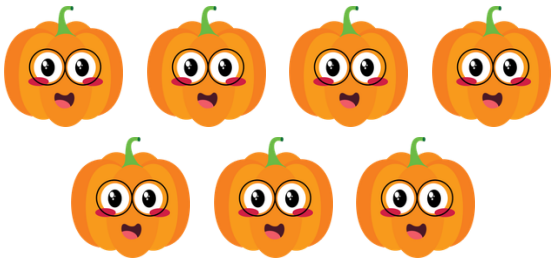	7-3 =

KIDDY MSK

Nume:

SCĂDERI

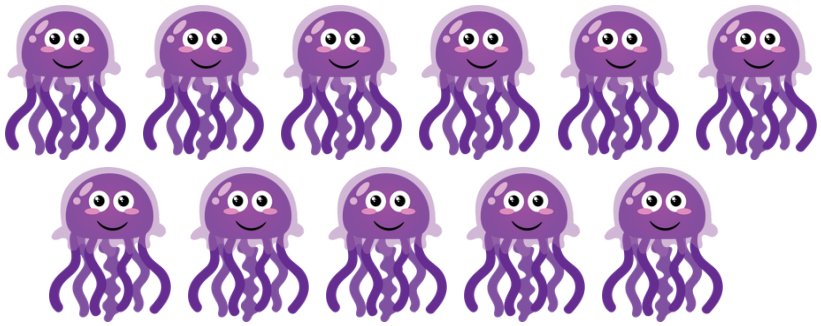	11-7 =
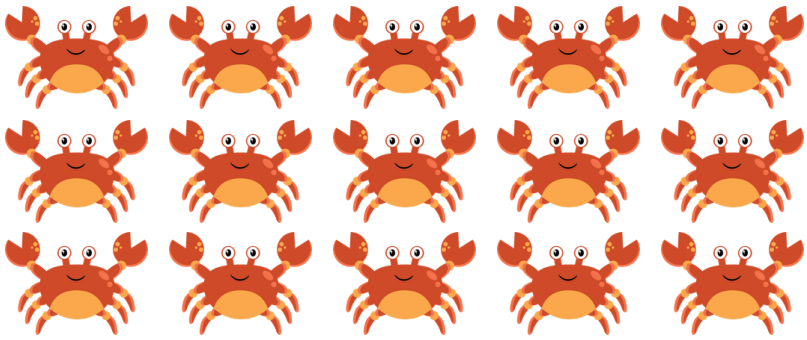	15-6 =
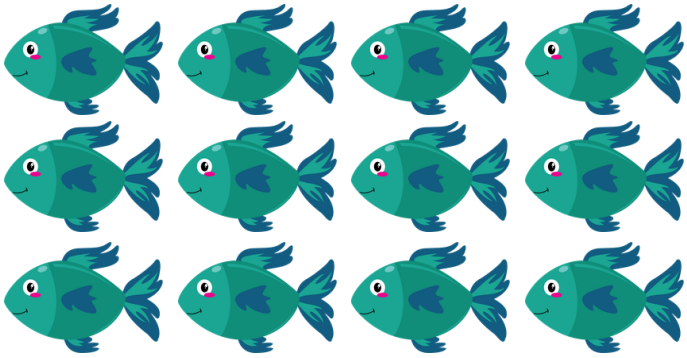	12-6 =
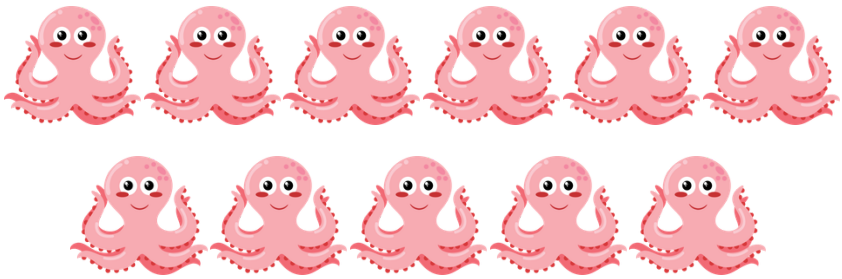	11-5 =

Nume:

SCĂDERI

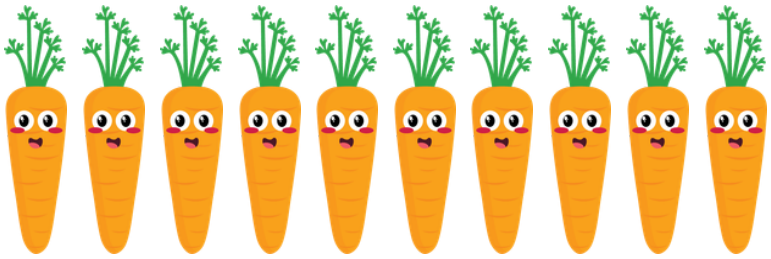	10-8 =
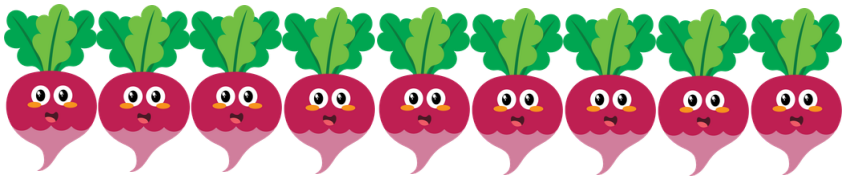	9-7 =
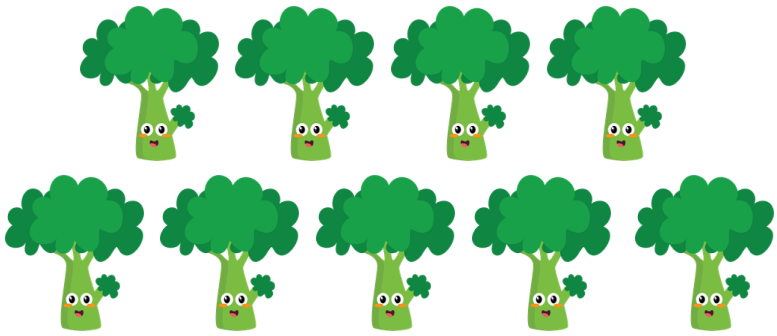	9-4 =
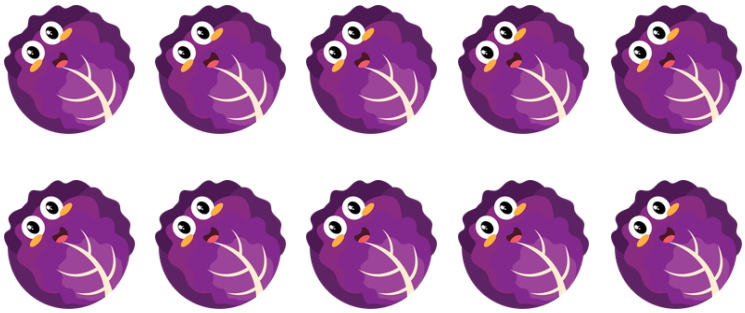	10-6 =